Welland Gouldsmith School

Mathematics

Class - KG

Time: 40 minutes

Fill in the missing numbers

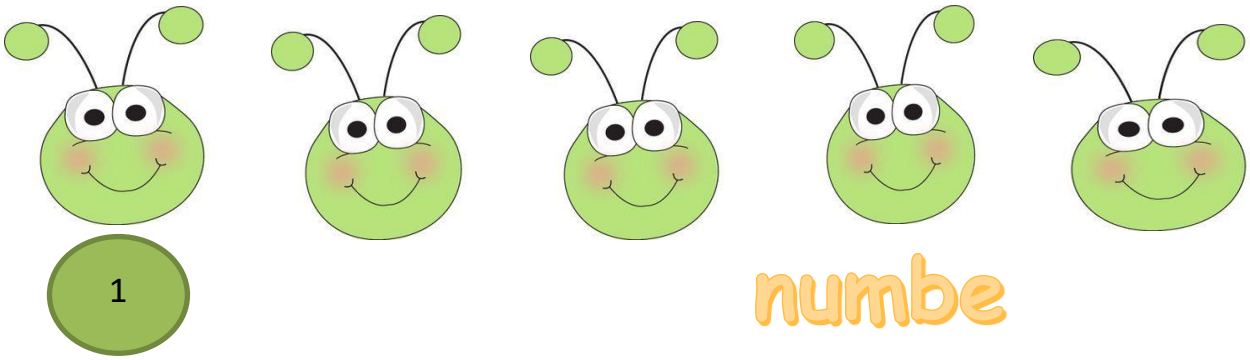

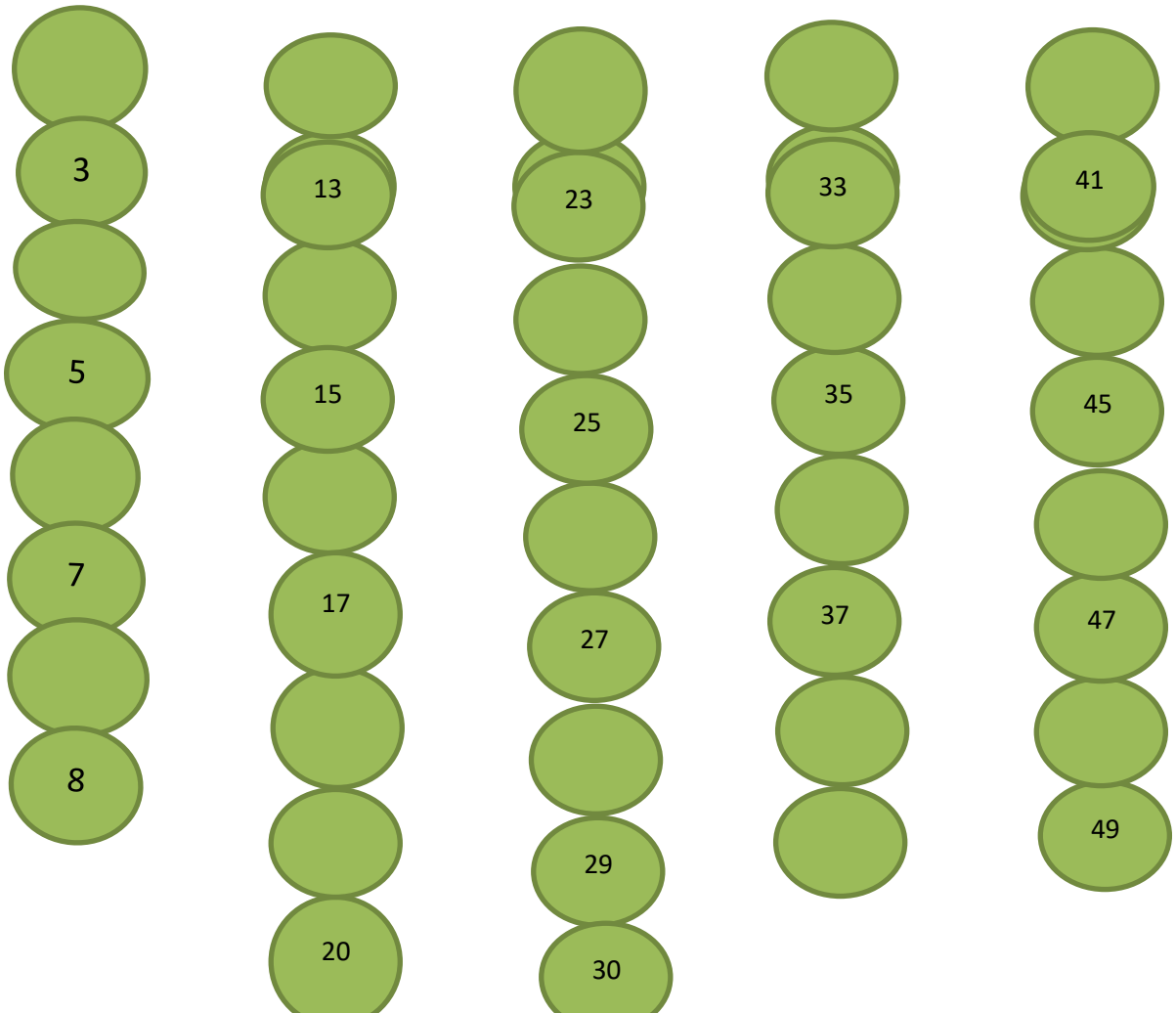

10

40

50

Farm Animal Counting

Count the number of each animal and write the number in the box

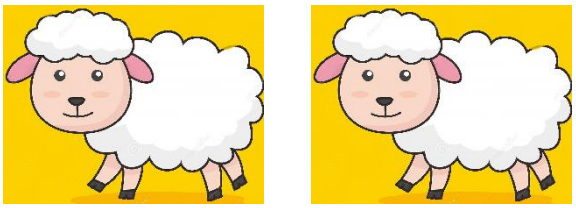	
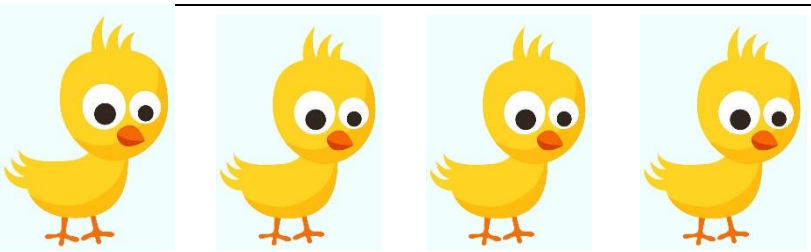	
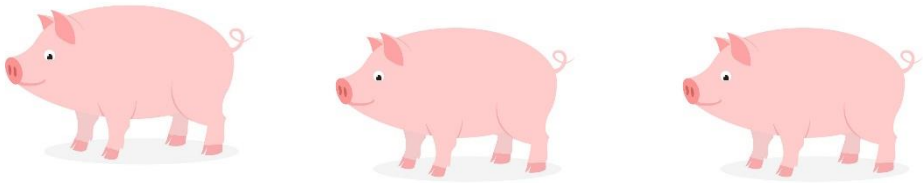	
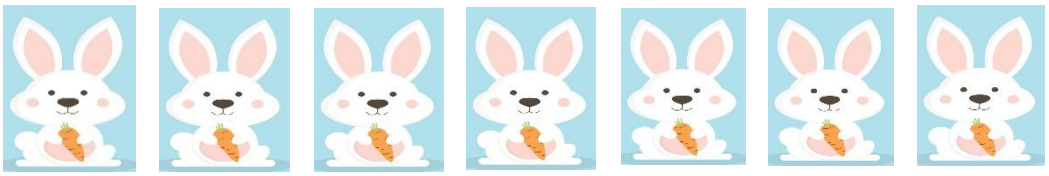	
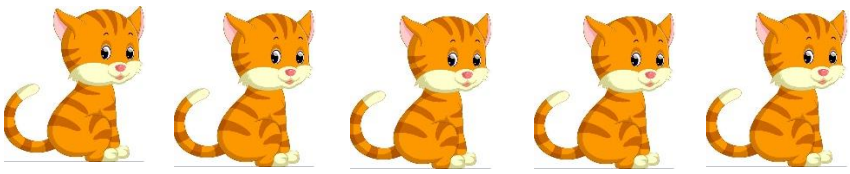	

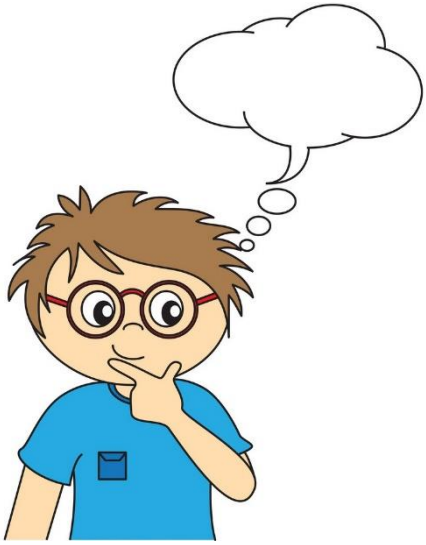

Draw the correct number of each item

5	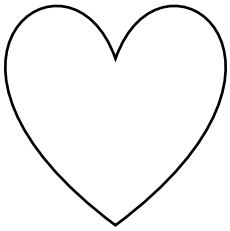	
3	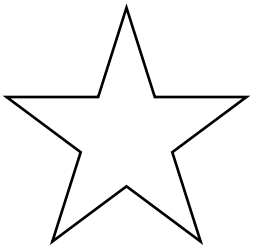	
4	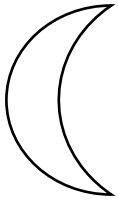	
1	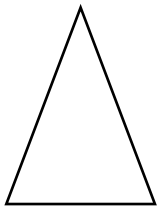	

2		

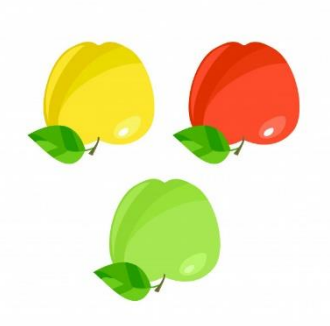

NUMBER MATCH

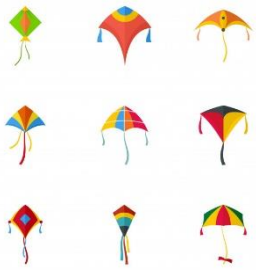

Draw a line from each number to the picture that shows how many

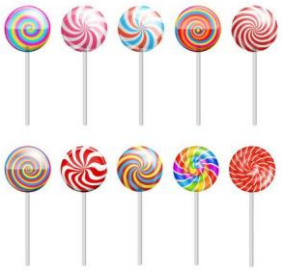

1

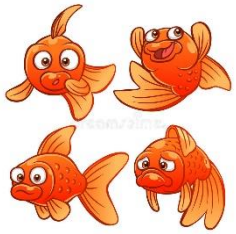

2

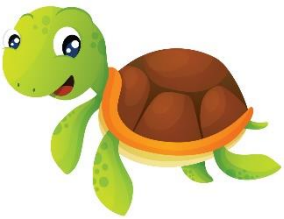

3

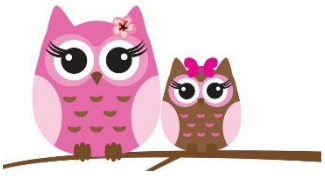

4

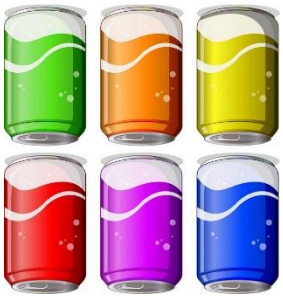

5

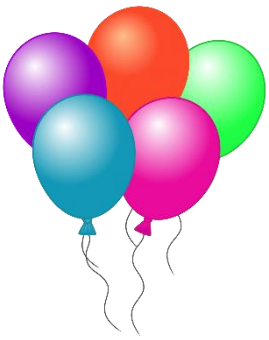

6

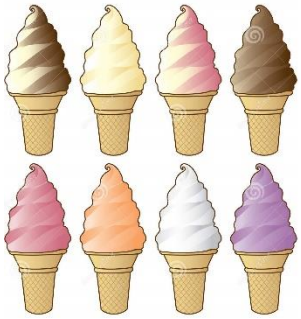

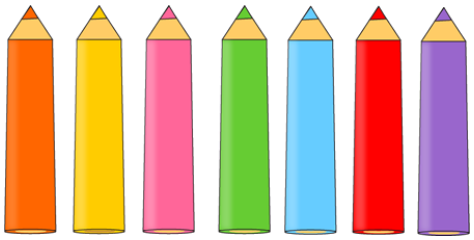

7

8

9

10

WHAT'S THE NUMBER?

Write the words in number form:

1. Seventeen _____
2. Nineteen _____
3. Seven _____
4. Fifteen _____
5. Twenty _____
6. Five _____
7. Forty-four _____
8. Sixty-two _____
9. Thirty-two _____
10. Seventy-two _____
11. Four _____
12. Ten _____

13. Zero _____

14. Thirteen _____

15. Three _____

16. Fifty-one _____

17. Sixteen _____

18. Nineteen _____

19.

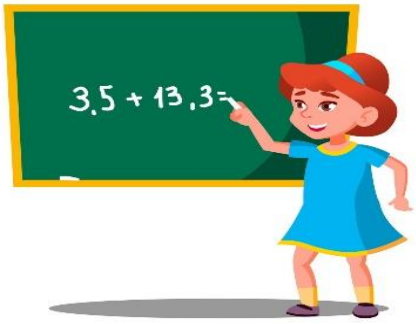

Forty -seven _____

20. Sixty-nine _____

21. Fifty-eight _____

22. Thirty-six _____

Write in words

a. 14 _____

b. 20 _____

c. 13 _____

d. 11 _____

e. 17 _____

f. 15 _____

g. 25 _____

h. 30 _____

i. 22 _____

j. 10 _____