Welland Gouldsmith School

Science

Class - I

Time: 40 minutes

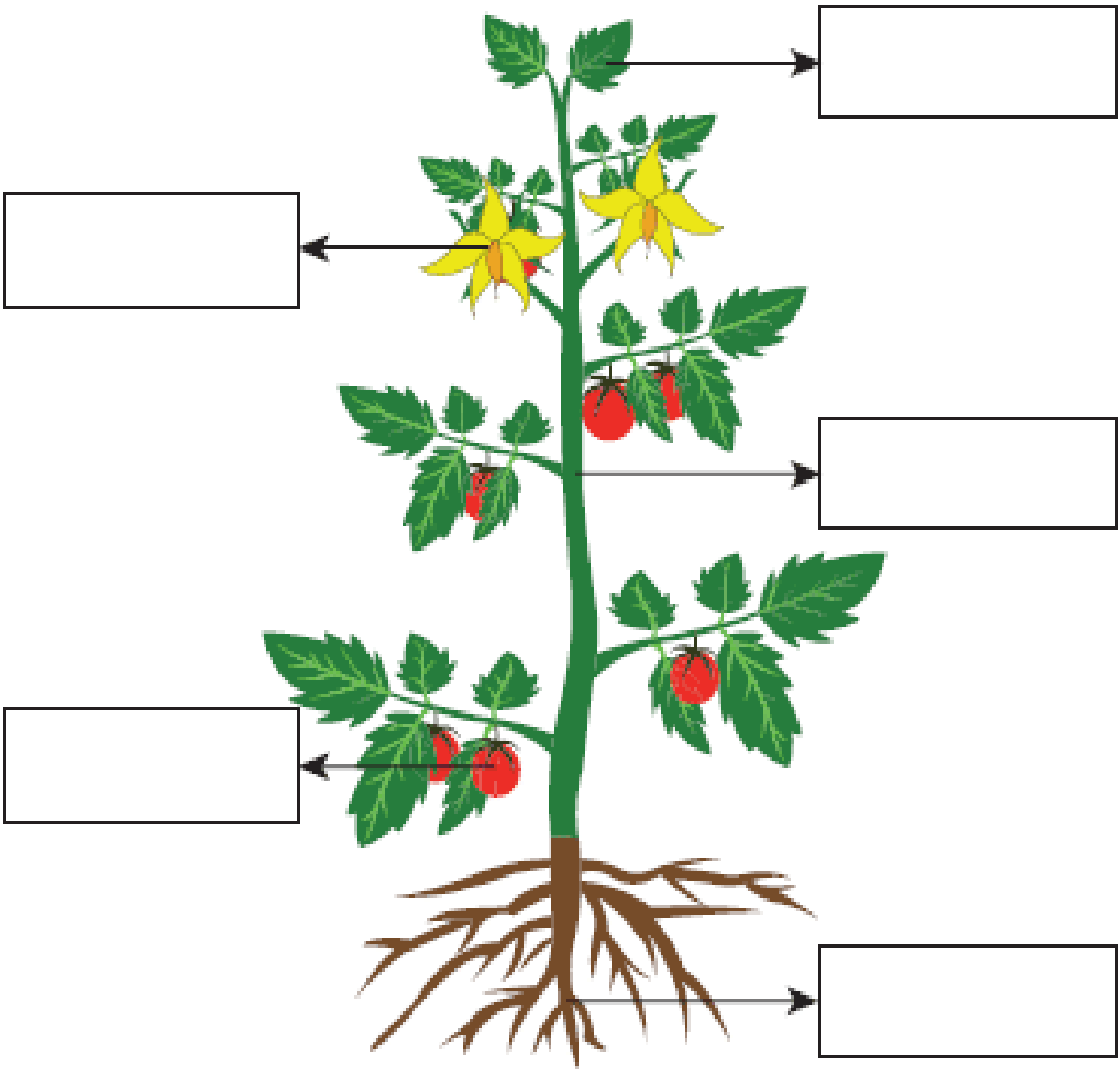

Observe the picture given below and identify the parts

labelled:

About Plants

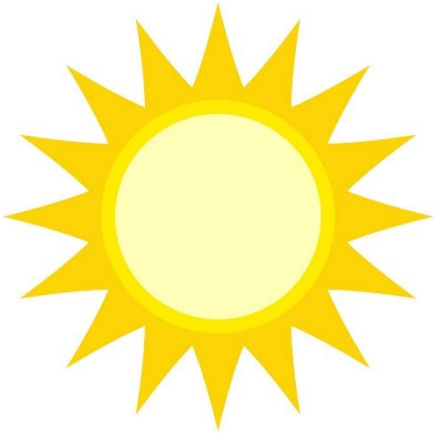

Fill in the blanks with words from the box.

leaves	stem	roots
sun	water	
flower		

1. To grow, a plant needs _____ and _____.
2. The _____ on the plant helps to make seeds and fruit.
3. The _____ absorb the water and hold the plant in the soil.

4. The _____ use the sun and air to make food for the plant.

5. The _____ brings water to the rest of the plant.

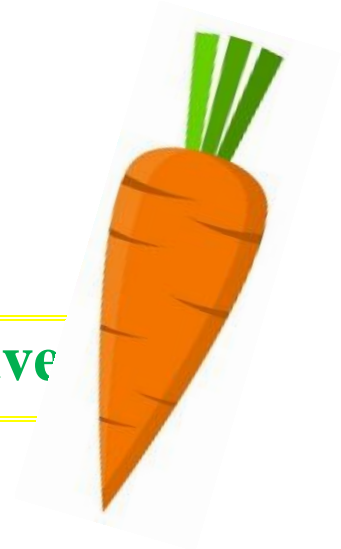

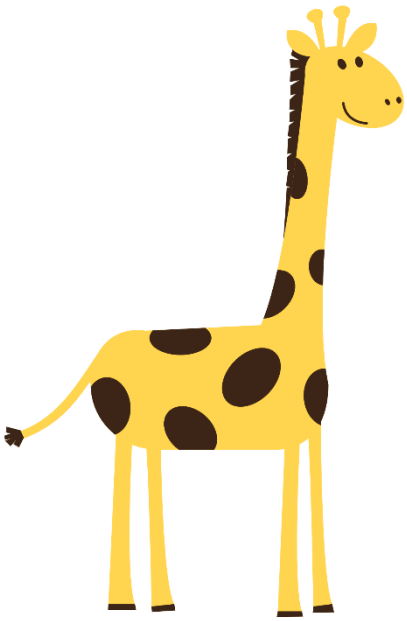

den **shed** **leave**

Fill in the blanks with the help of the given words:

a. Rabbits like to eat _____.

b. A lion lives in the _____.

c. Cows are kept in the _____.

d. Giraffes like to eat _____.

e. A baby tiger is called a _____.

Write good habit or bad habit

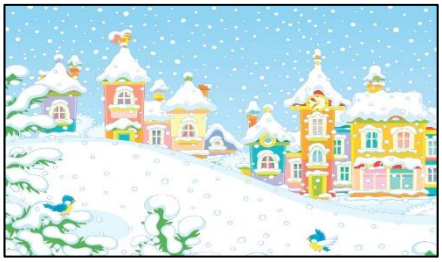

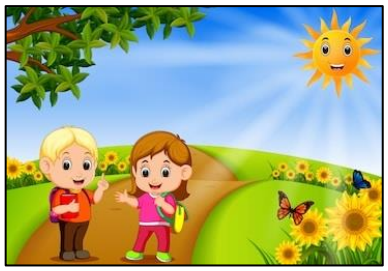

a. Writing on the wall _____.

b. Sitting too close to the television _____.

c. Taking bath daily _____.

d. Leaving the tap running _____.

e.

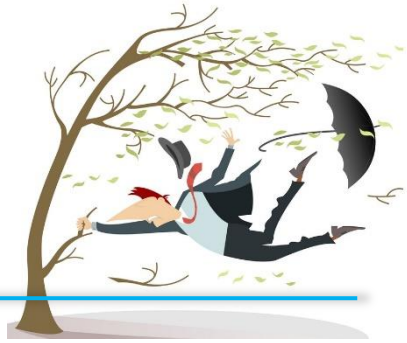

Brushing your teeth _____.

How's the weather?

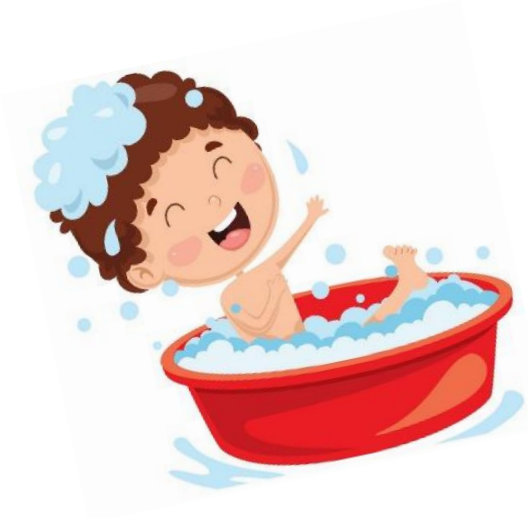

Complete the sentence with the correct weather word:

1.

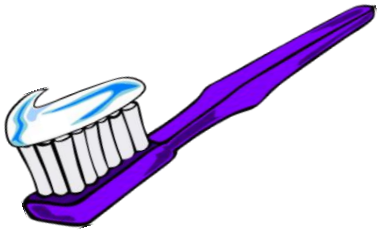

It is a _____ day.

2. It is a _____ day.

3. It is a _____ day.

4. It is a 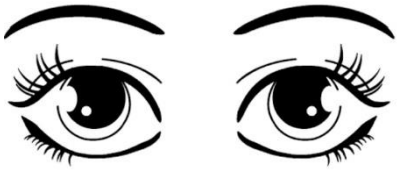 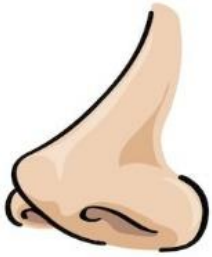

_____ day.

5. It is a _____ day.

6.

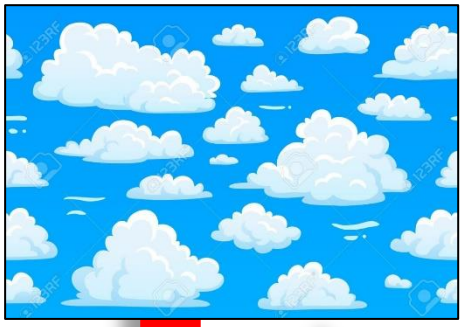

It is a _____ day.

Five Senses

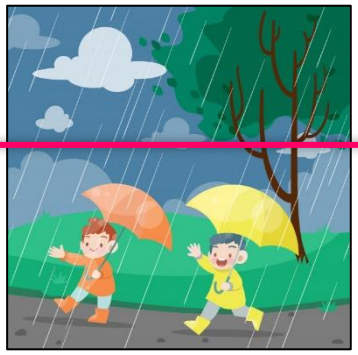

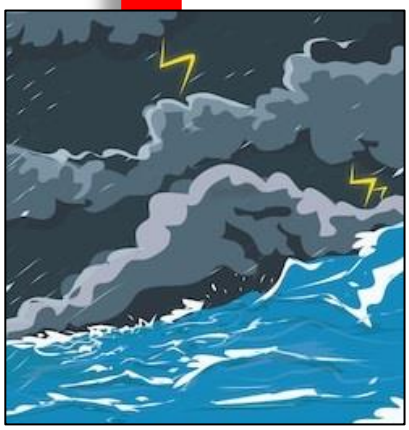

1. I 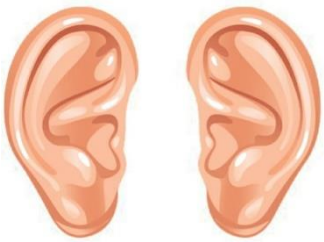 use 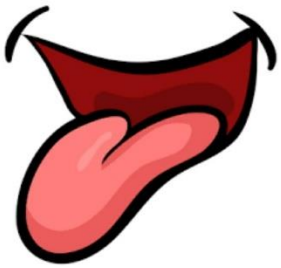 my 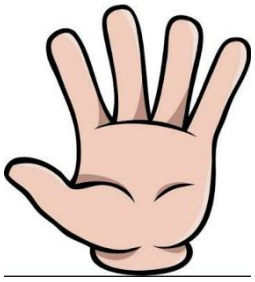

_____ to see.

2. I use my _____ to smell.

3. _____ are used to hear sounds.

4. My _____ can touch things.

5. I use my _____ to taste.