WELLAND GOULDSMITH SCHOOL

MY PATH TO MATHS

CLASS: 1 **TIME: 30 Minutes**

Everything around us has some shape.

Match and colour the shapes:

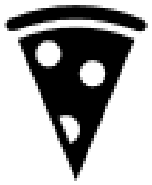	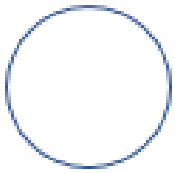
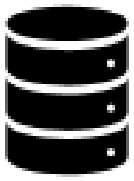	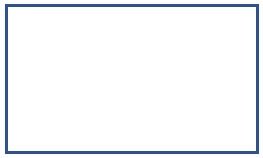
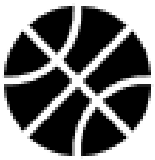	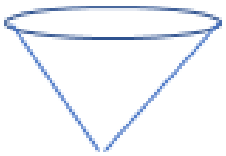
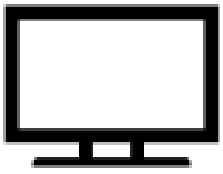	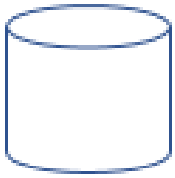

Draw 2 objects from your surrounding that are similar to these shapes:

A square has all four sides equal.

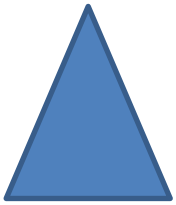		
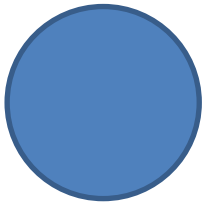		
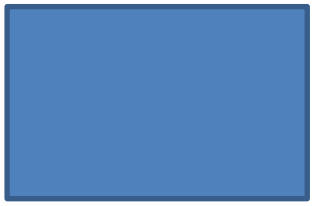		
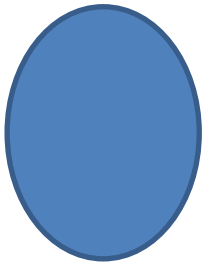		
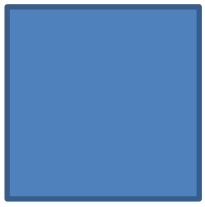		

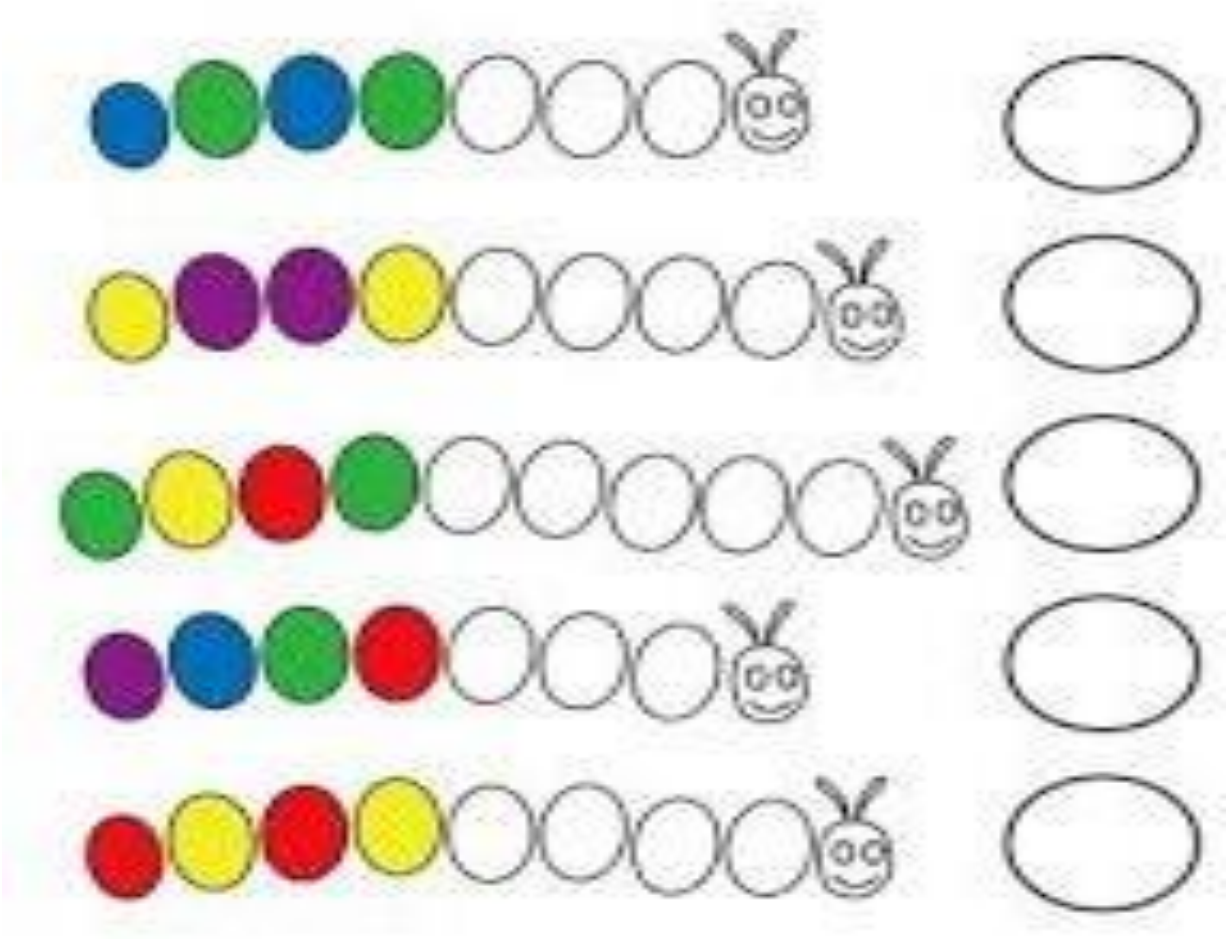

Continue the colour pattern and write the sum in the circle provided:

A rainbow has 7 colours.

Violet. Indigo, Blue, Green, Yellow, Orange, Red.

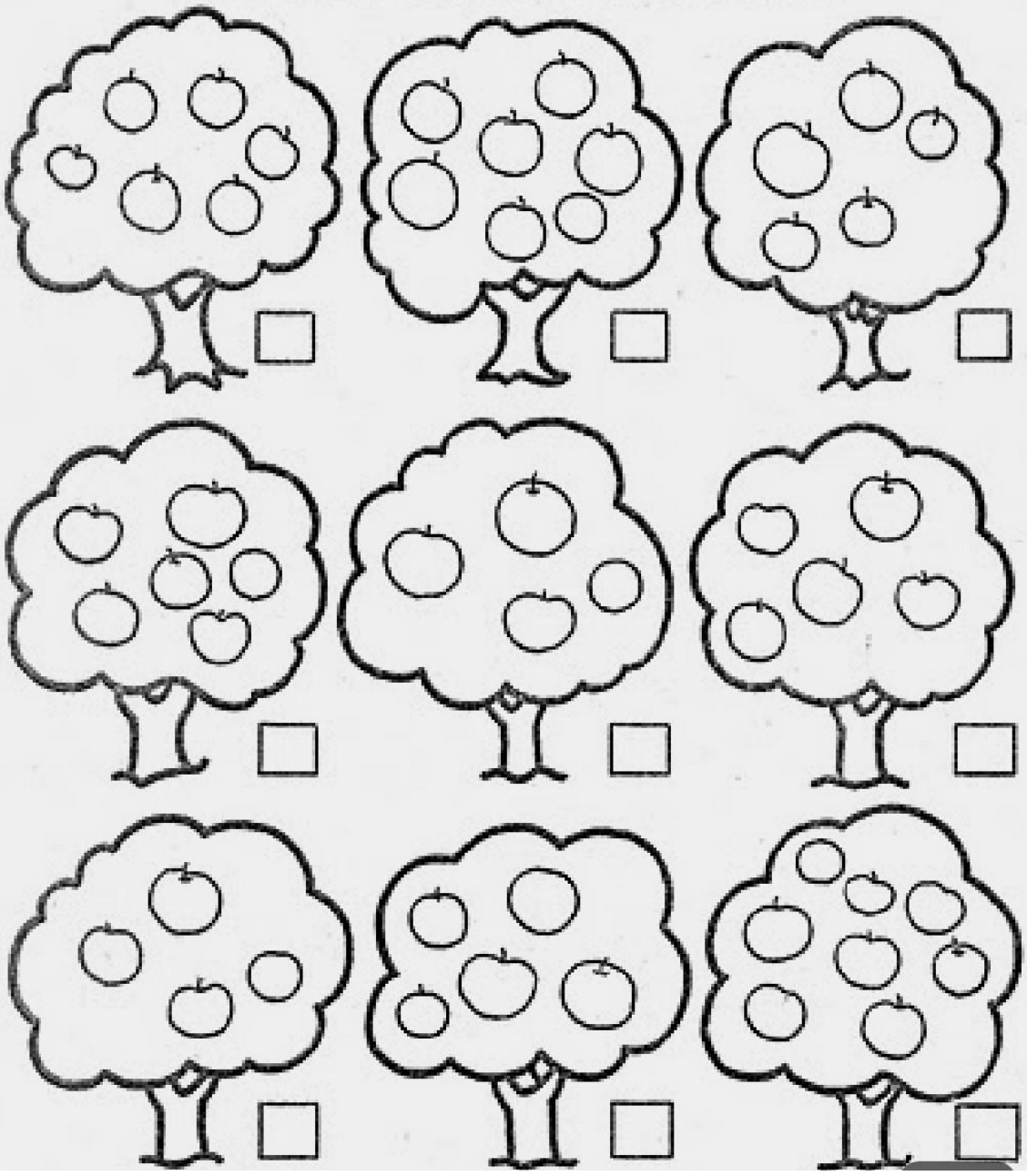

HOW MANY APPLE TREES DO YOU SEE? ☐

NOW COUNT THE APPLES ON EACH TREE.

LADYBUG ADDITION

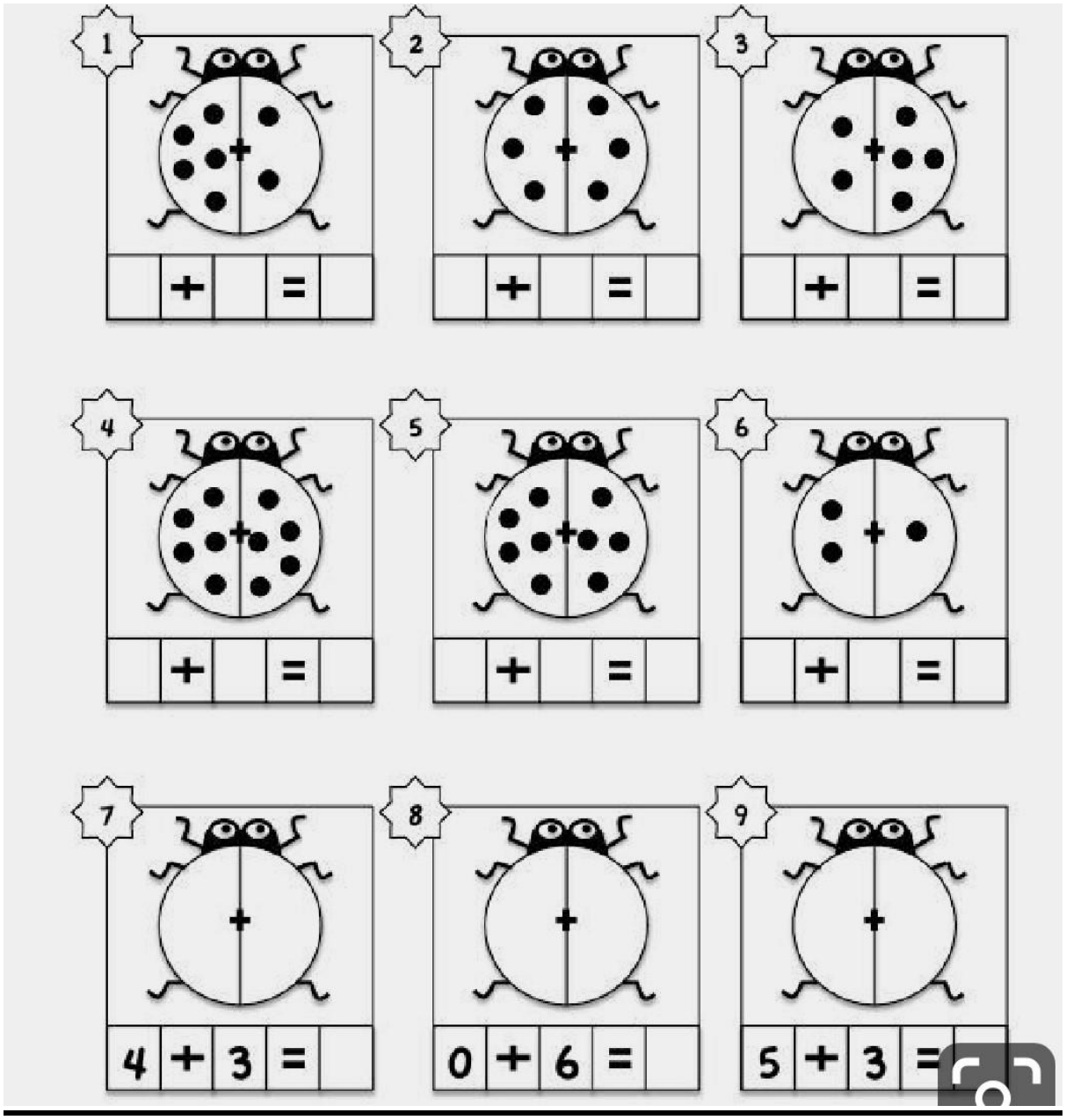

FILL ME ACCORDING TO MY COLOUR:

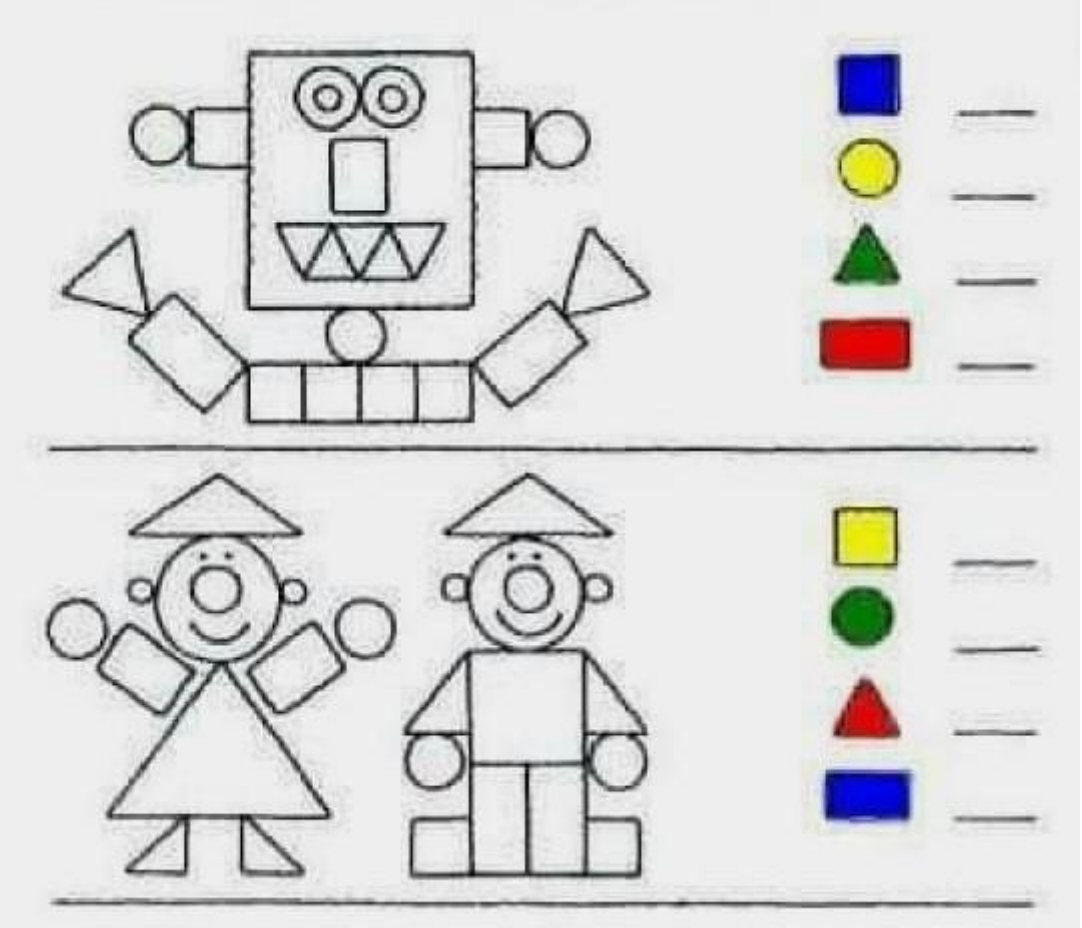